WARM UP 20

Name: _____

1. a.

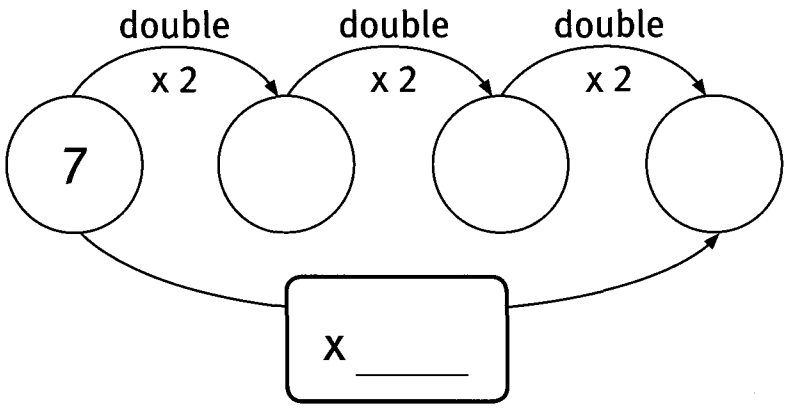

Double 7 then double and double again.
Write the answers in the circles.

b. Write a number in the box above.
Write the number sentence.

7 x _____ = _____

2. a.

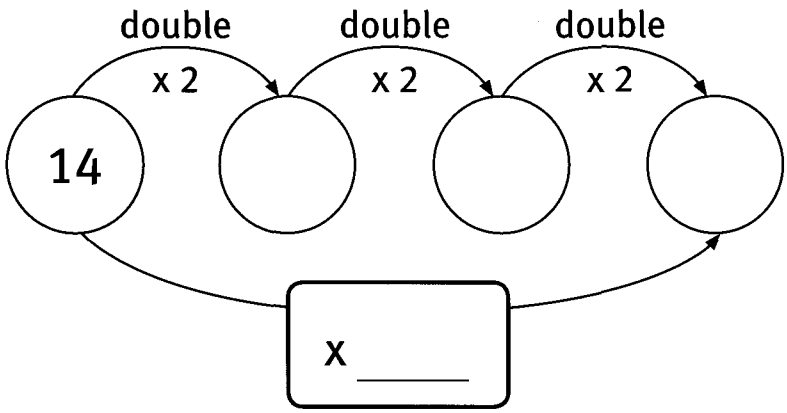

Complete this picture.

b. Write the number sentence.

14 x _____ = _____

3. Write some other number sentences you could solve using this method.

_____ x 8 = _____ | _____ x 8 = _____ | _____ x 8 = _____

© ORIGO Publications Permission is given to instructors to reproduce this page for classroom use.

Name: _____

WORK OUT 20

1. Complete each picture. Write the number sentence.

a.

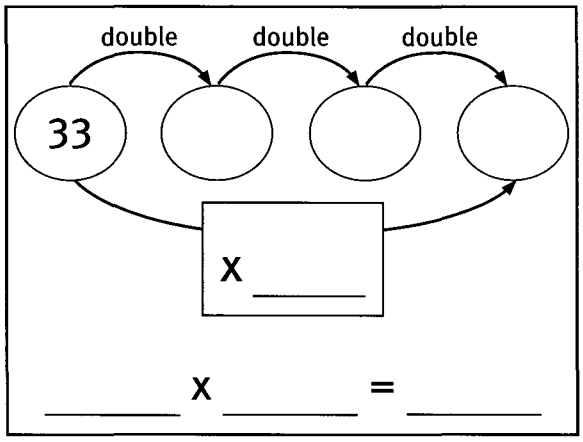

_____ x _____ = _____

b.

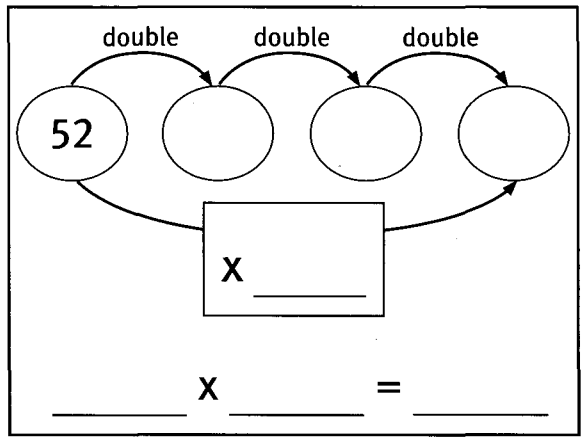

_____ x _____ = _____

2. Think double double double to complete these number sentences.

a. 35 x 8 = _____ = 8 x 35

b. 104 x 8 = _____ = 8 x 104

c. 15 x 8 = _____ = 8 x 15

d. 122 x 8 = _____ = 8 x 122

3. Write the OUT and IN numbers.

a.

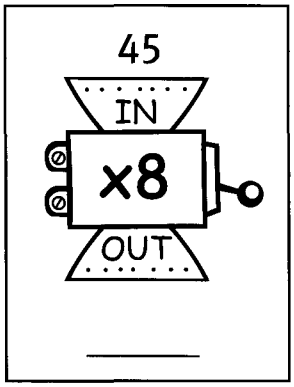

_____

b.

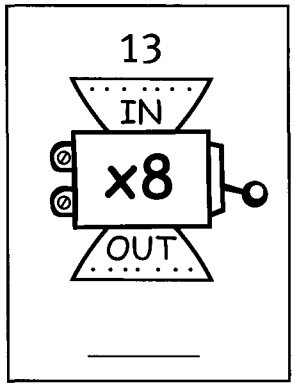

_____

c.

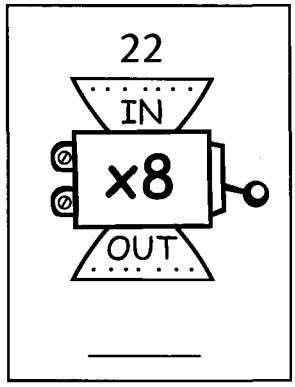

_____

d.

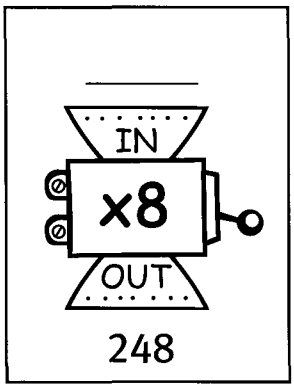

_____

e.

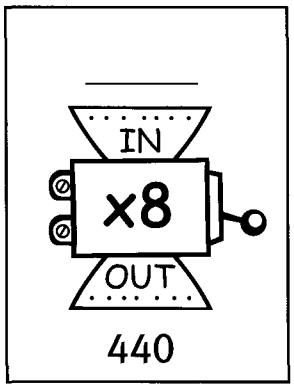

_____

f.

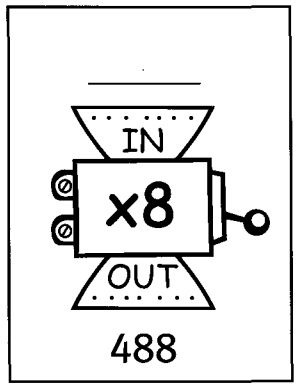

_____

© ORIGO Publications Permission is given to instructors to reproduce this page for classroom use.