Level C

Number Worlds™

Accelerate Math Success

Student Workbook

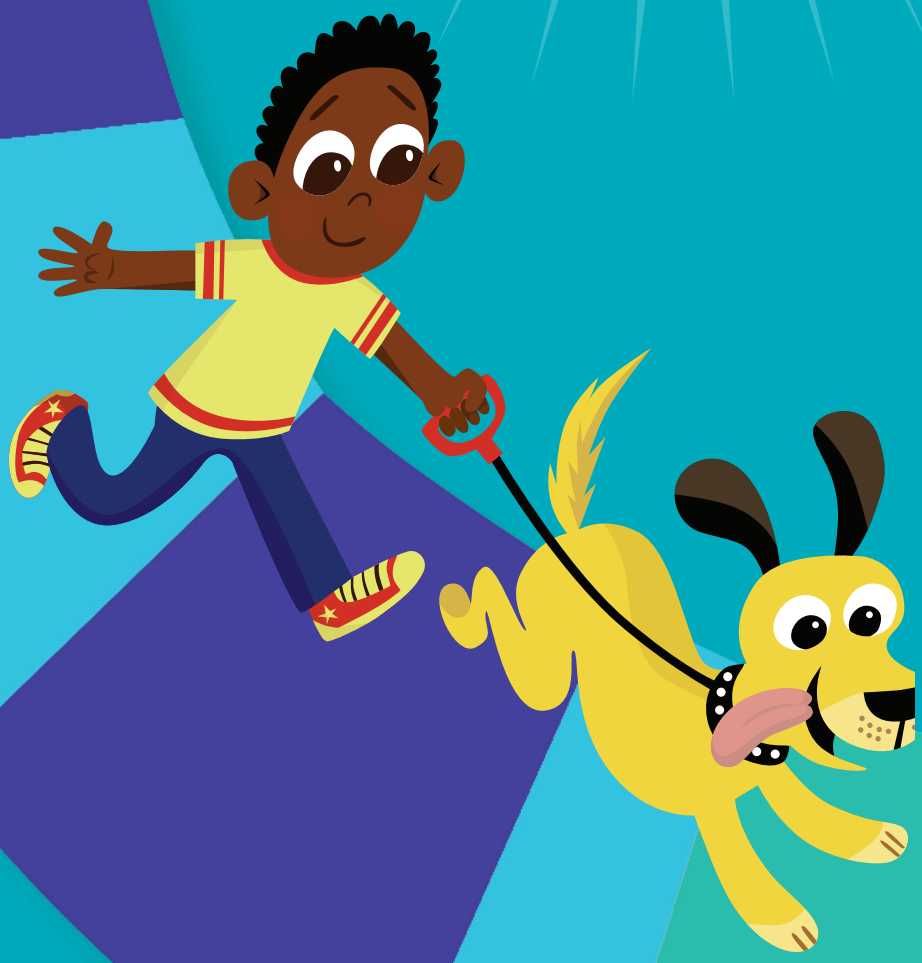

McGraw Hill Education

Elevator Game

Name _____ Date _____

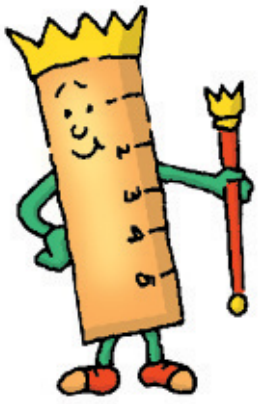

Write the answer.

1.

8 − 4 = _____

2.

10 − 3 = _____

3.

4 − 2 = _____

4.

7 − 3 = _____

Number Line to 100

Name _____ Date _____

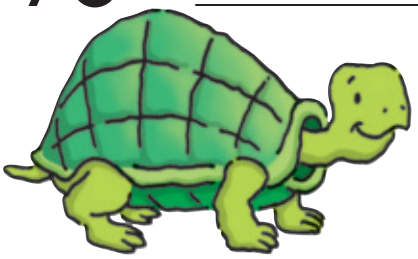

Write the missing number.

1.

43 44 _____ 46 47

2.

24 _____ 26 27 28

3.

68 69 _____ 71 72

4.

96 97 98 _____ 100

Review

Name _____ Date _____

Write the answer.

1.

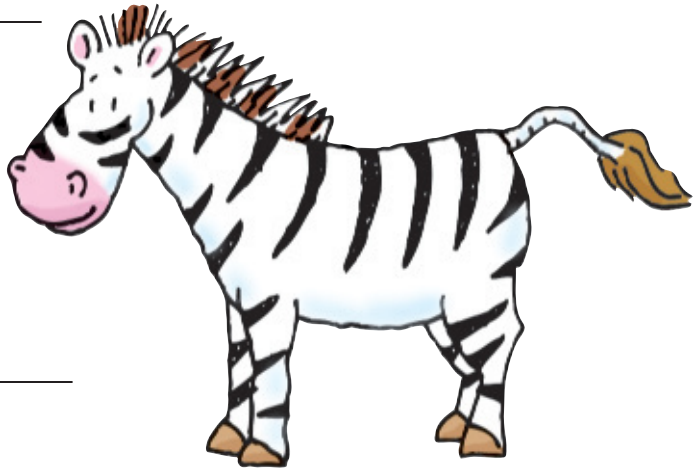

5 − 4 = _____

2.

14 − 2 = _____

Write the missing number.

3.

28 _____ 30 31 32

4.

55 56 57 _____ 59

Number Worlds™

Accelerate Math Success

Student Workbook

Engage with your mathematics program!

PLAY interactive online games and activities.

SOLVE complex math problems with digital math tools.

COLLABORATE with classmates in project-based learning.

McGraw Hill Education

www.mheonline.com
SE640482